Which key is highlighted?

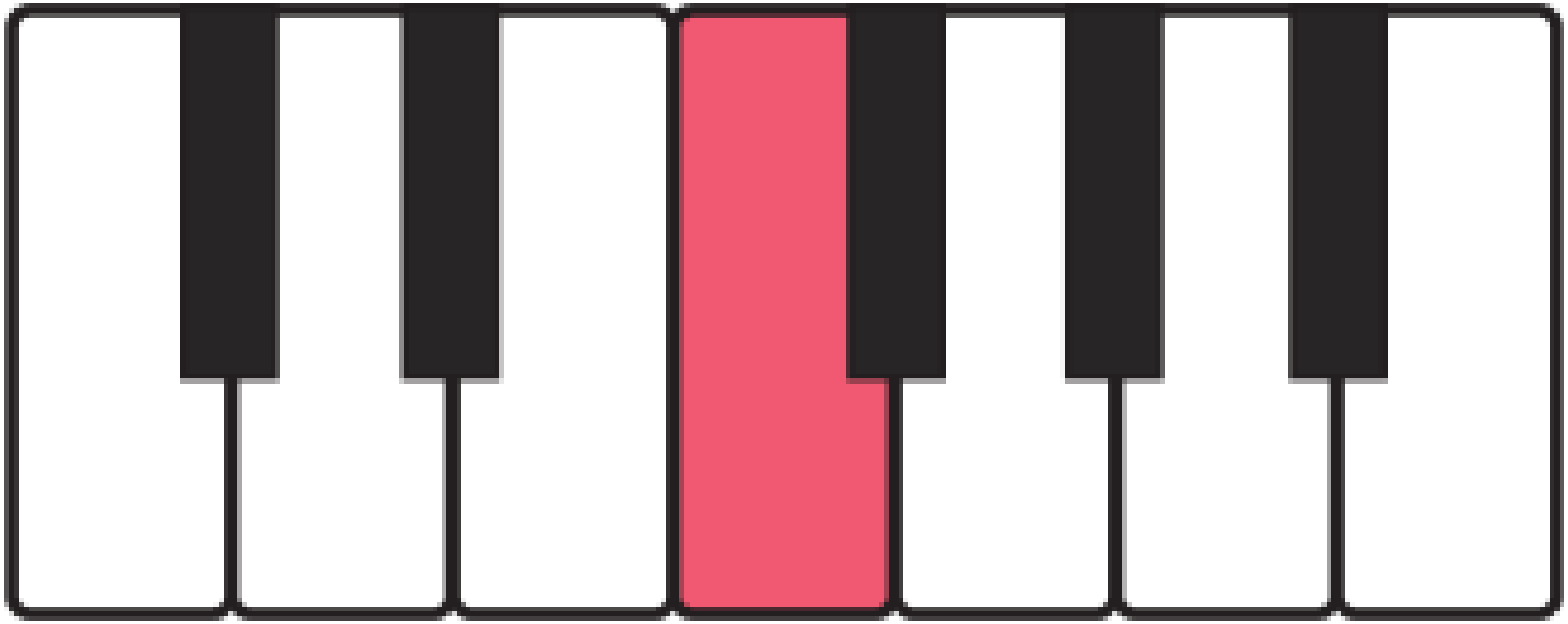

Which key is highlighted?

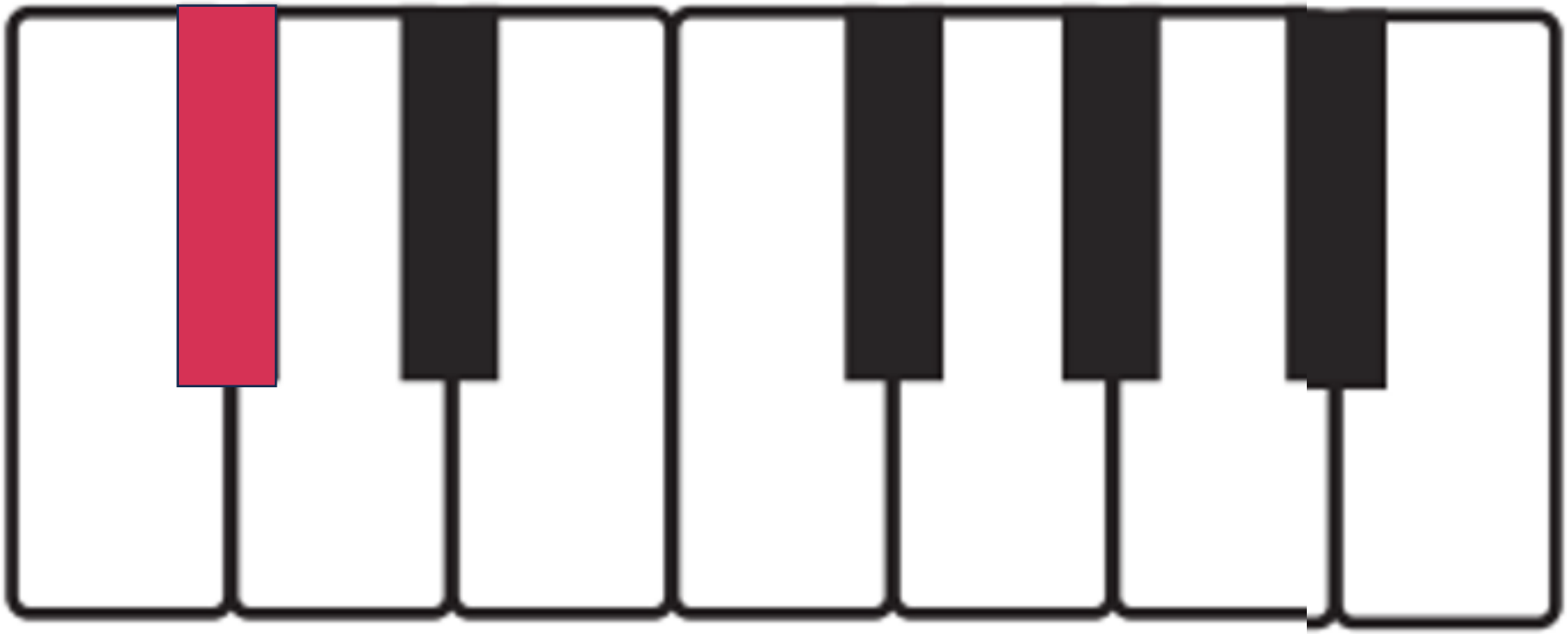

Which key is highlighted?

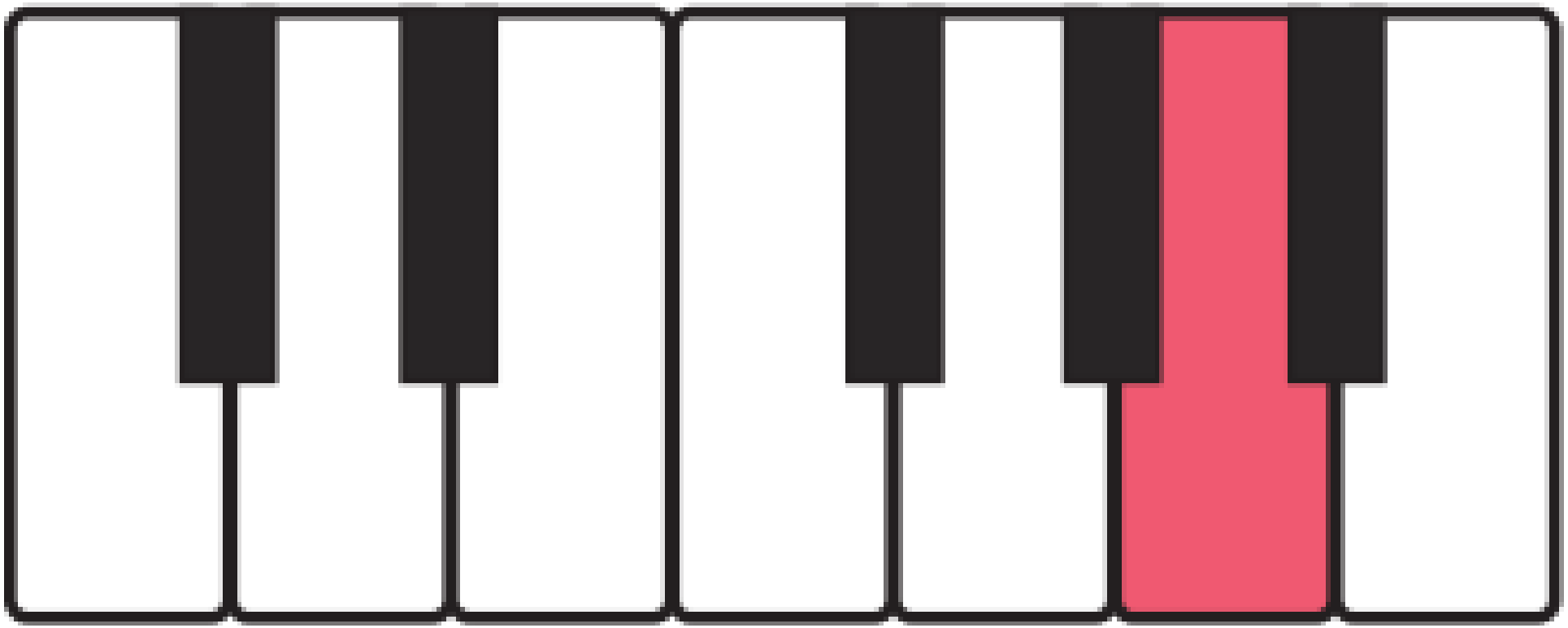

Which key is highlighted?

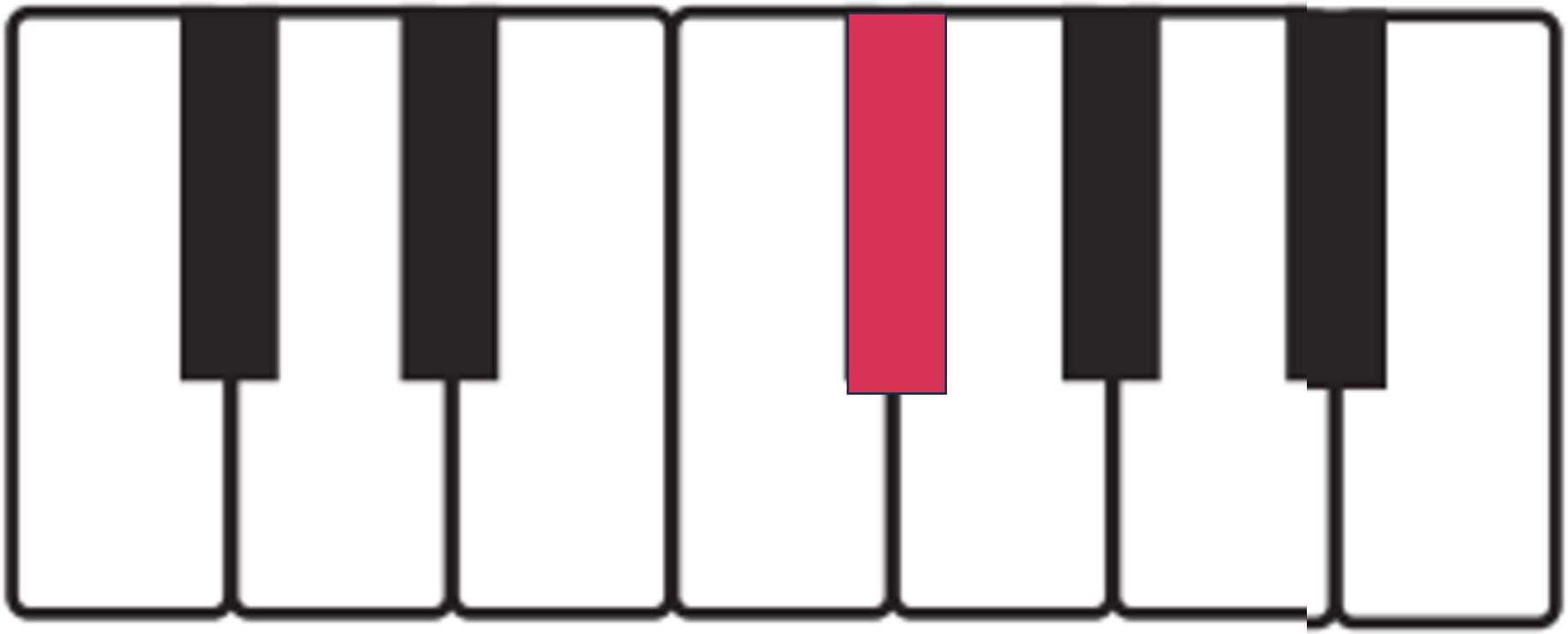

Which key is highlighted?

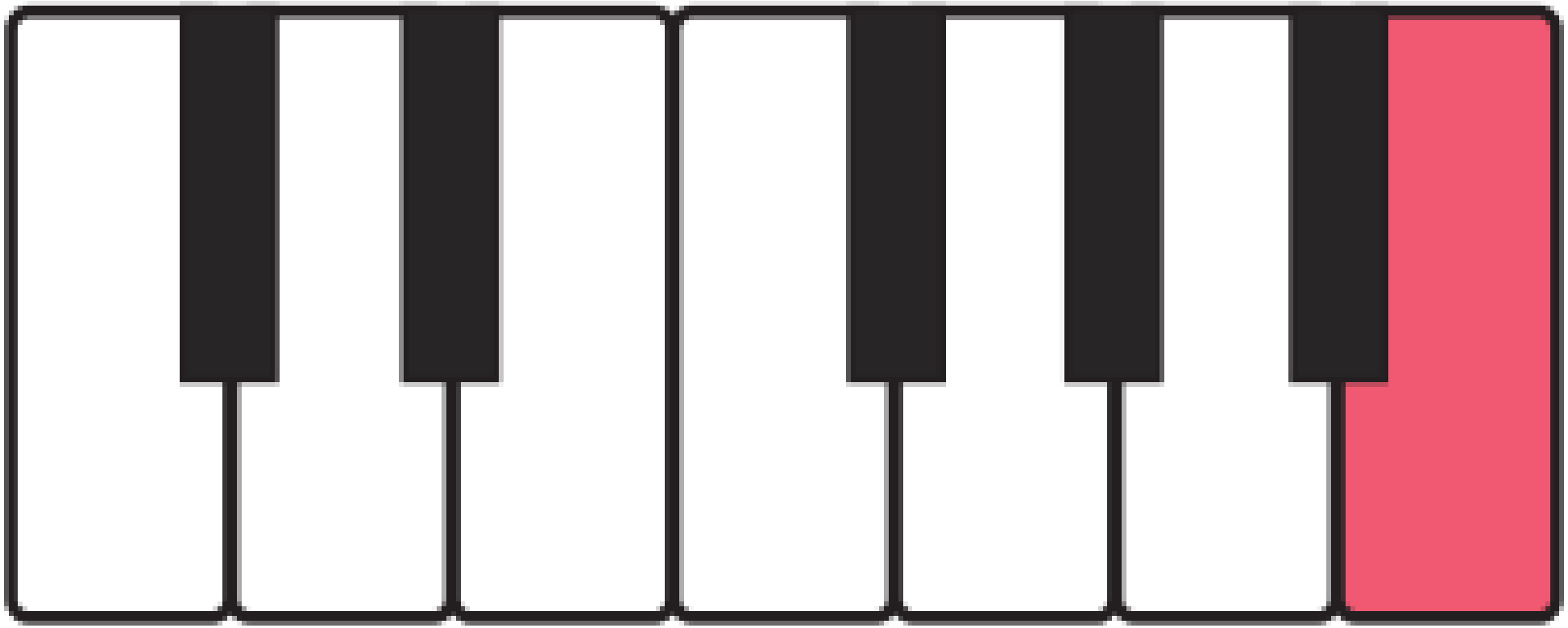

Which key is highlighted?

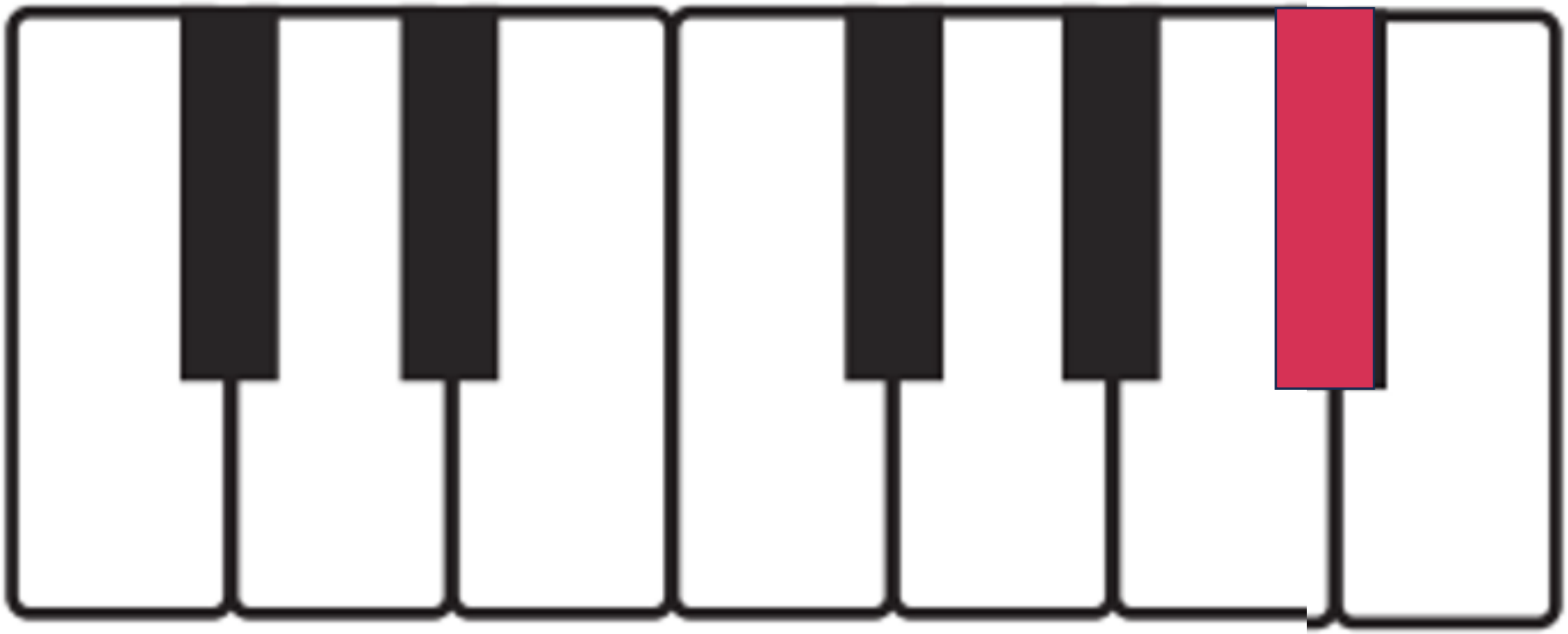

Which key is highlighted?

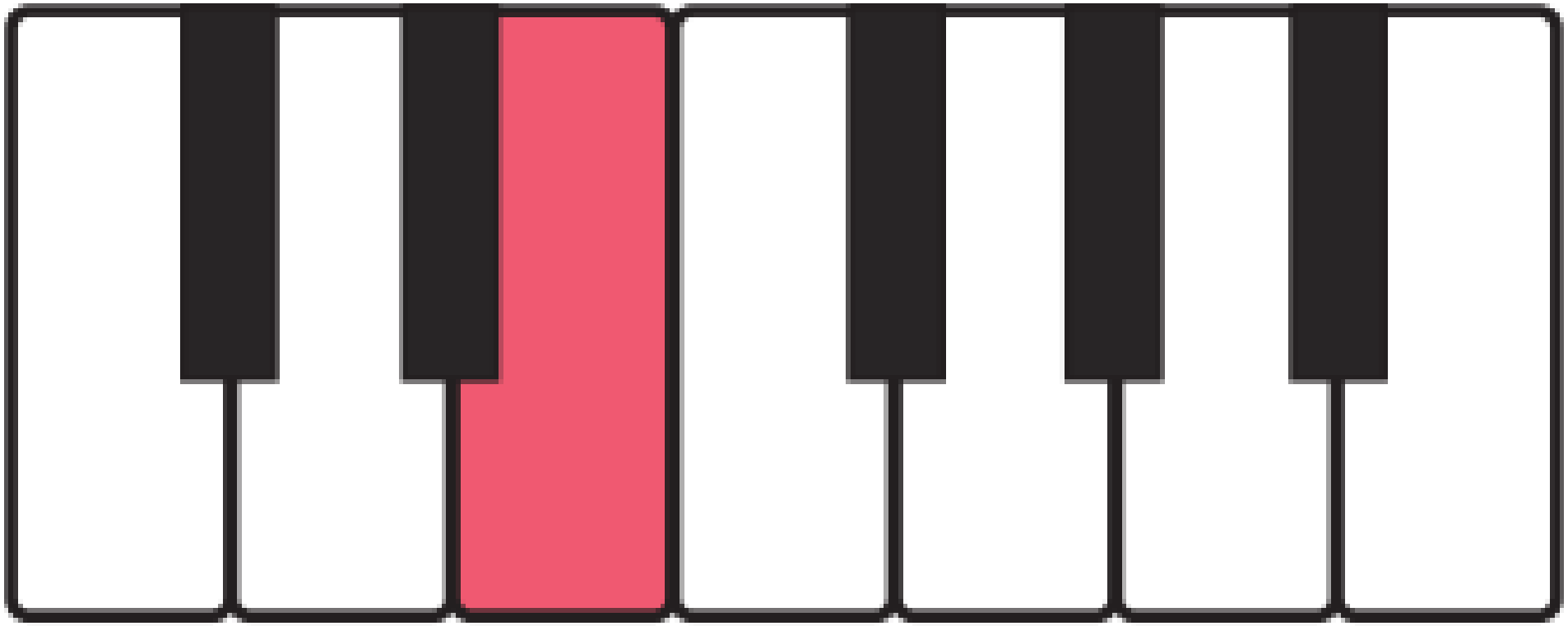

Which key is highlighted?

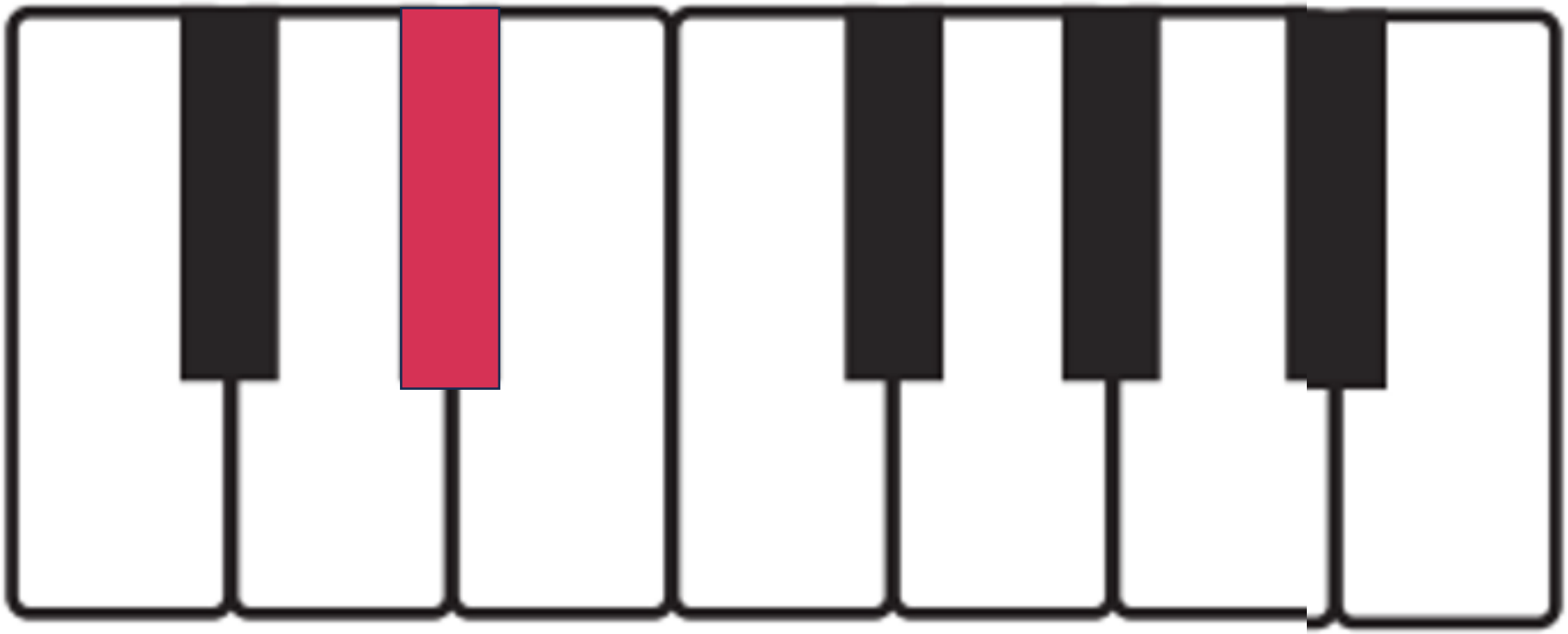

Which key is highlighted?

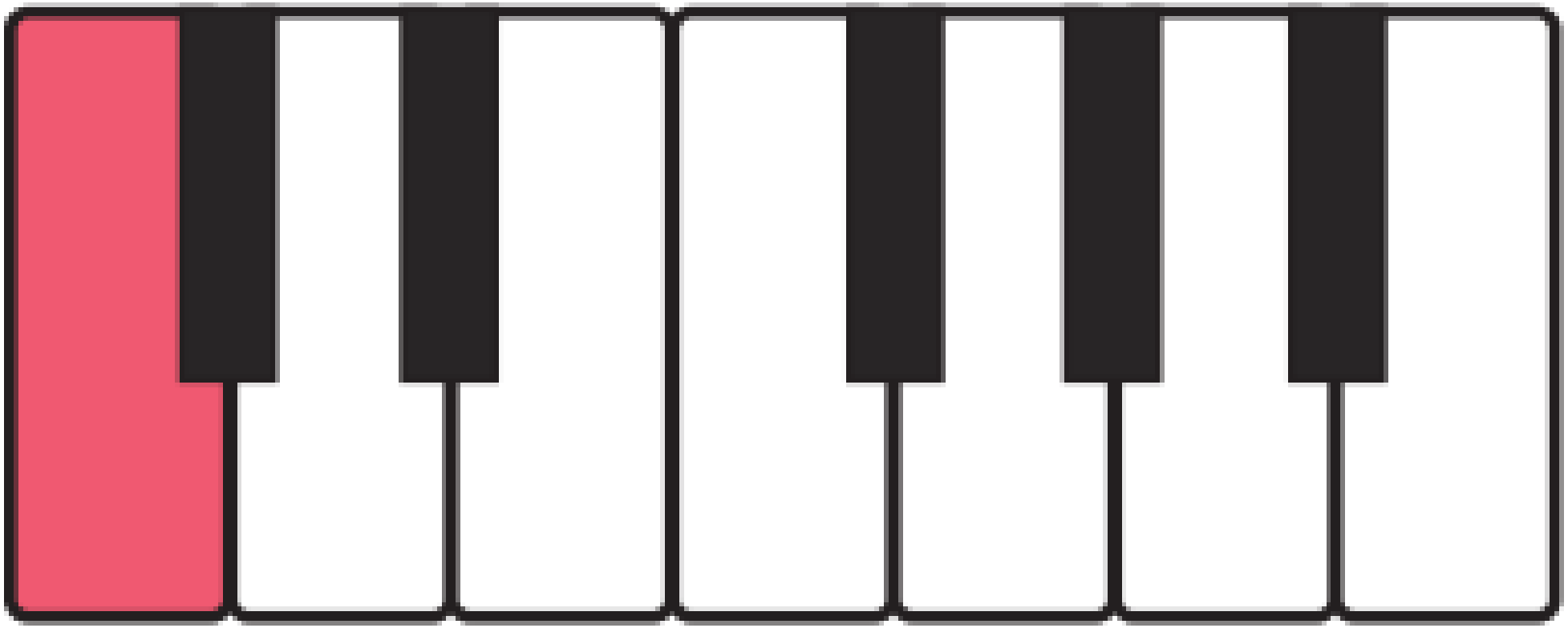

Which key is highlighted?

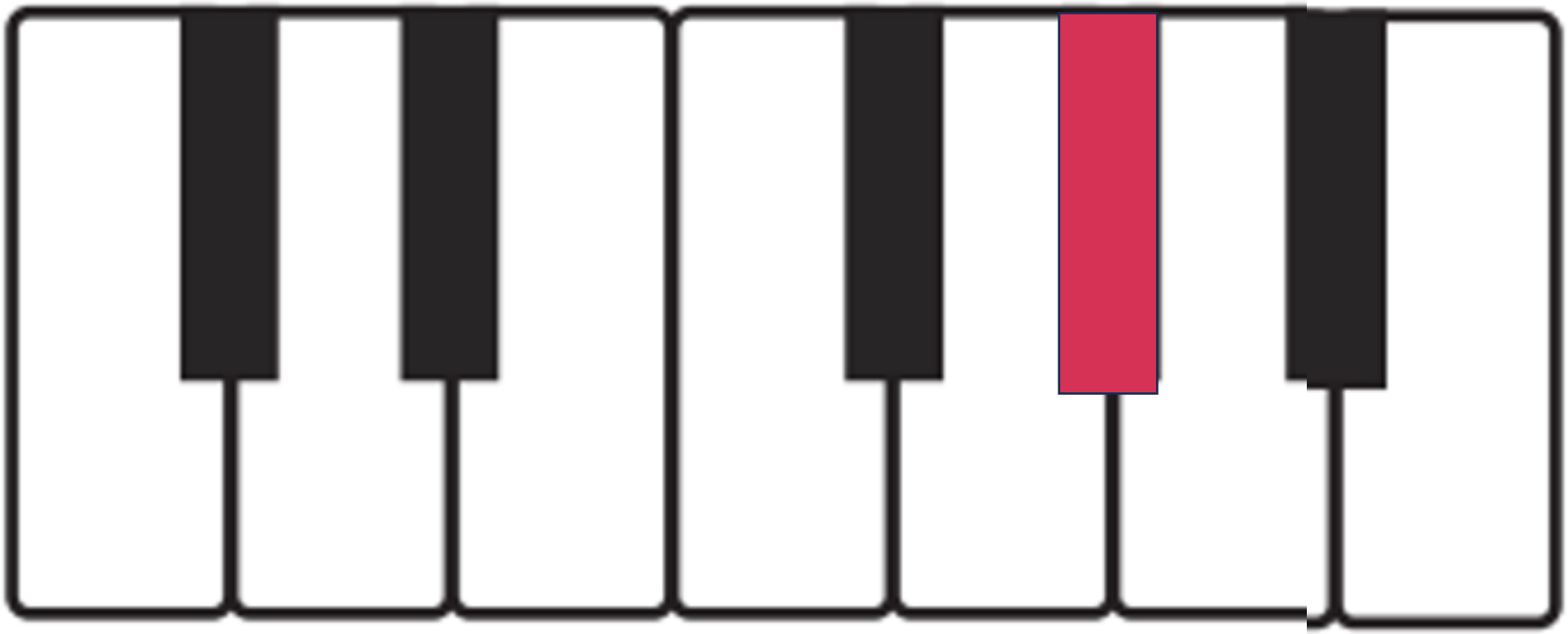

Which key is highlighted?

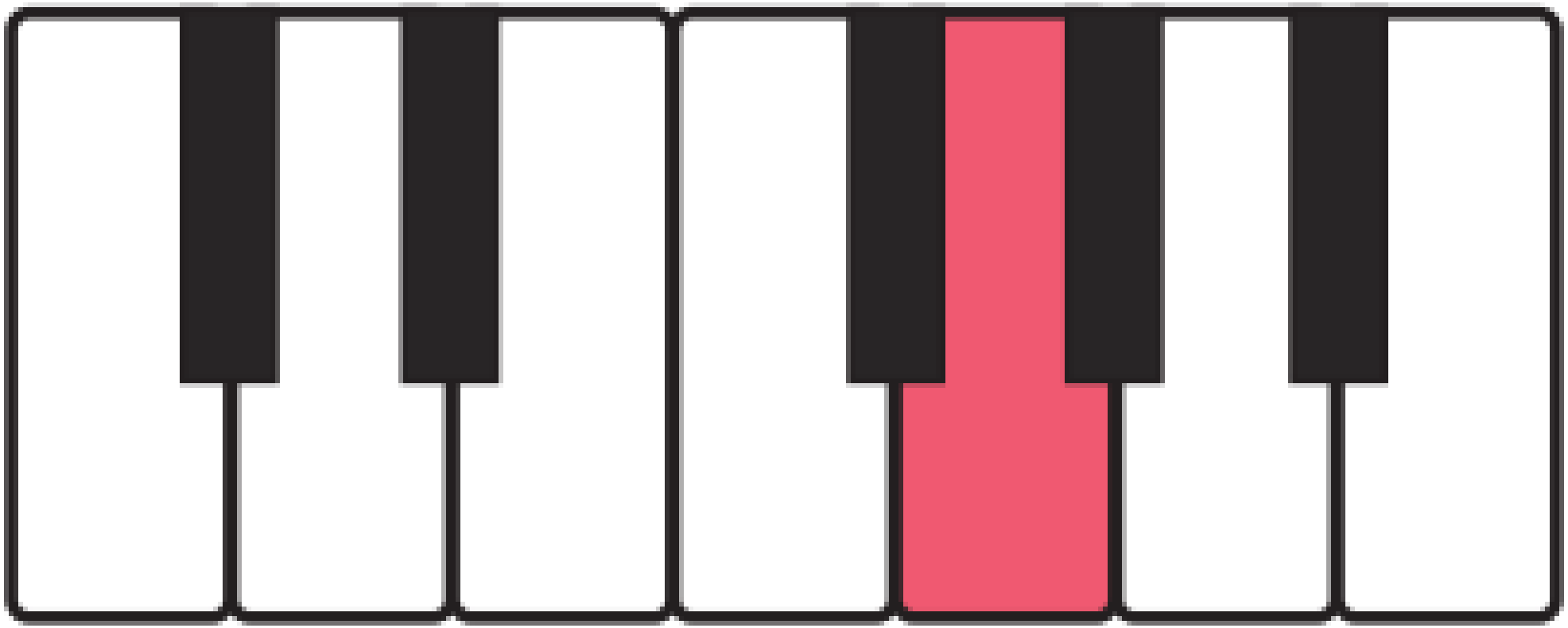

Which key is highlighted?

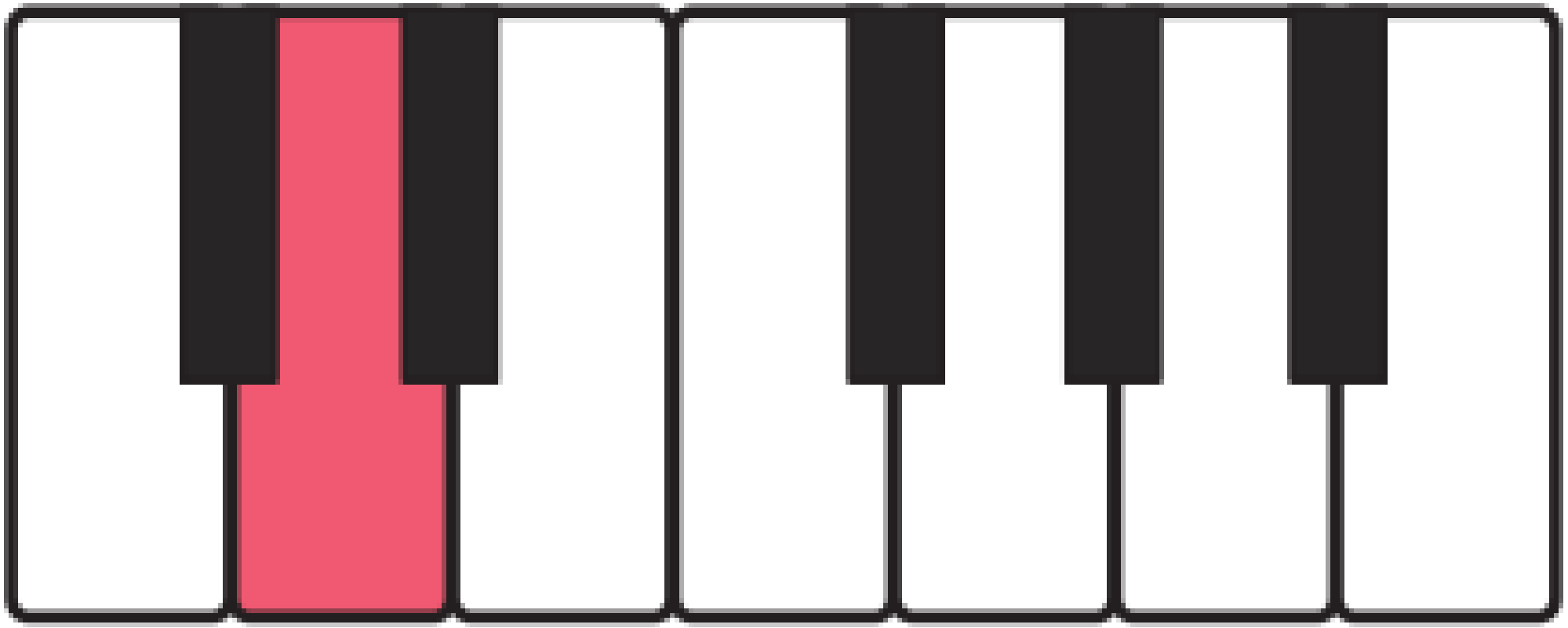

Which key is highlighted?

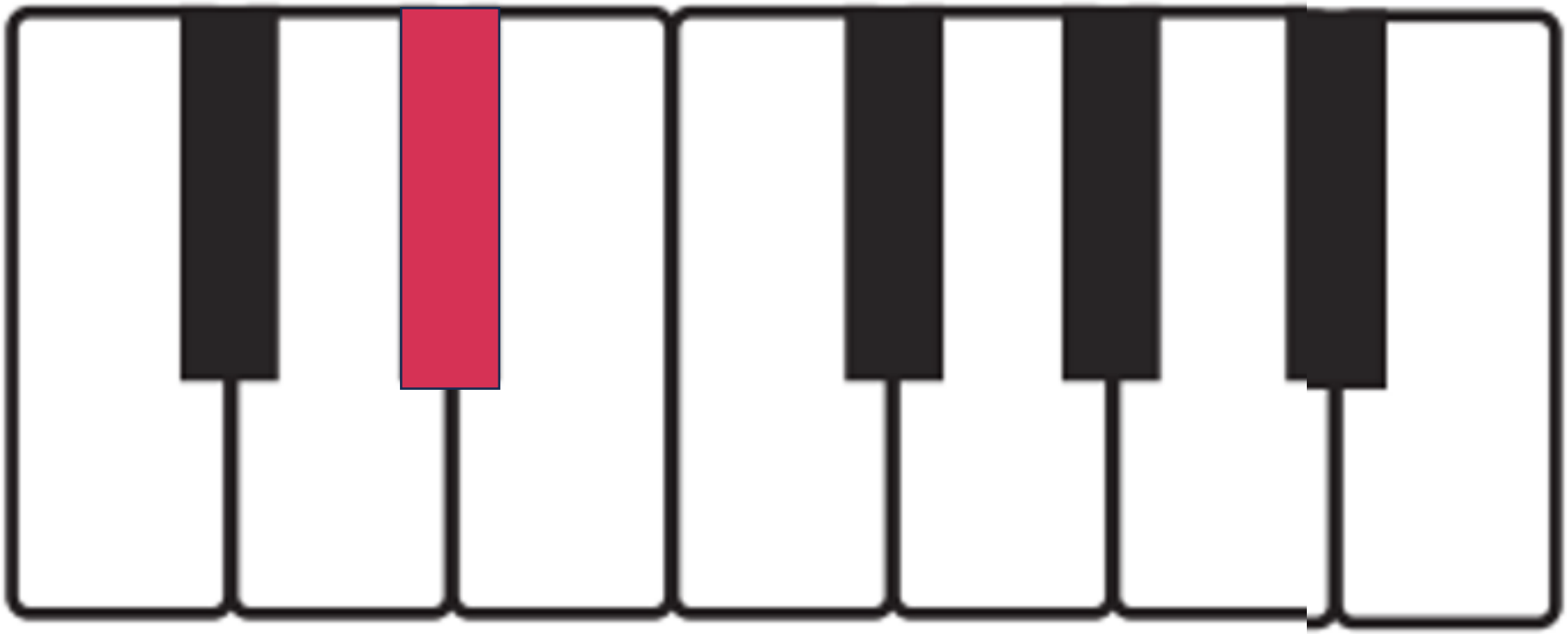

Which key is highlighted?

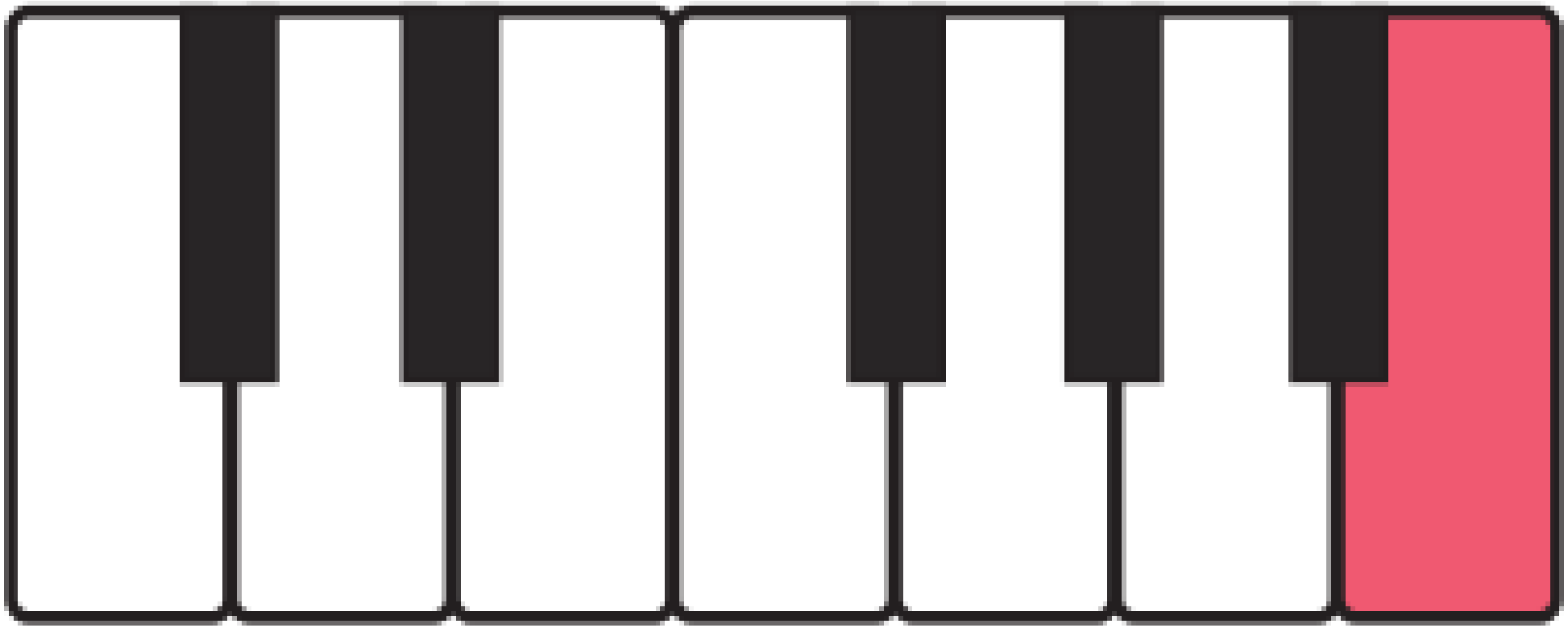

Which key is highlighted?

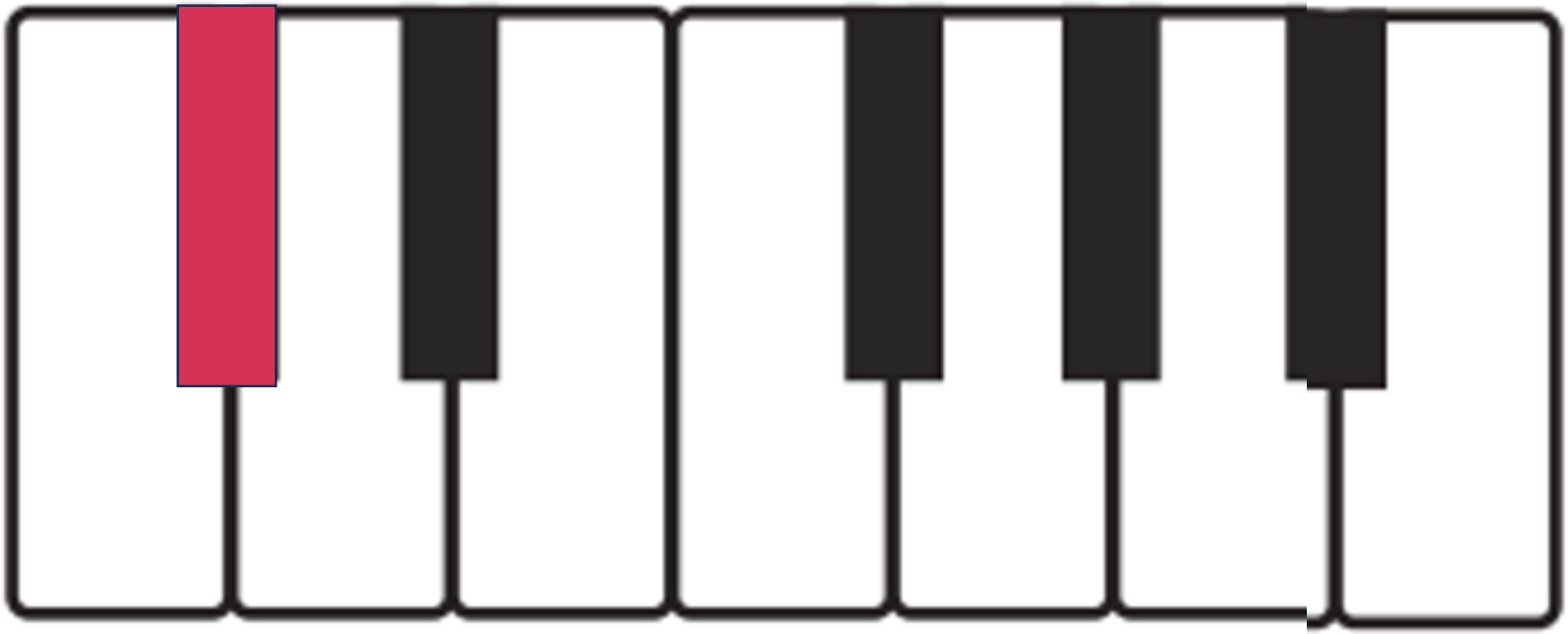

Which key is highlighted?

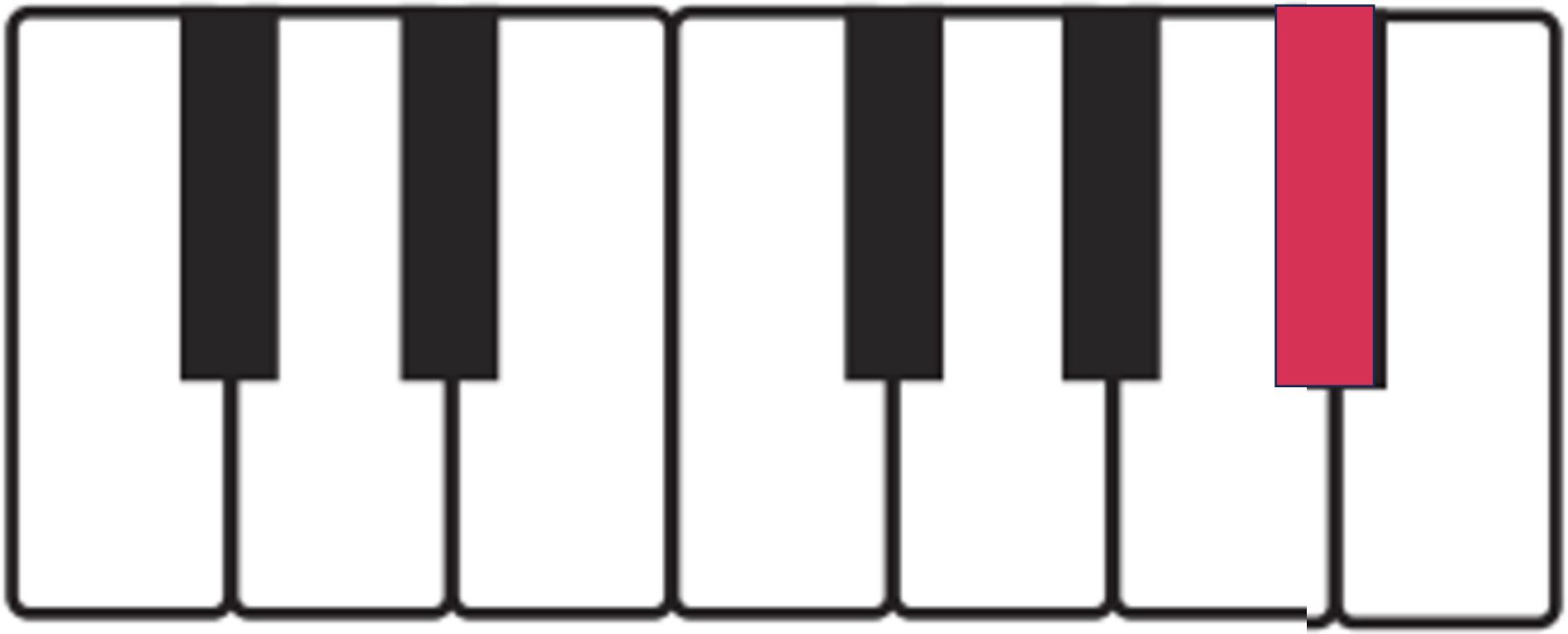

Which key is highlighted?

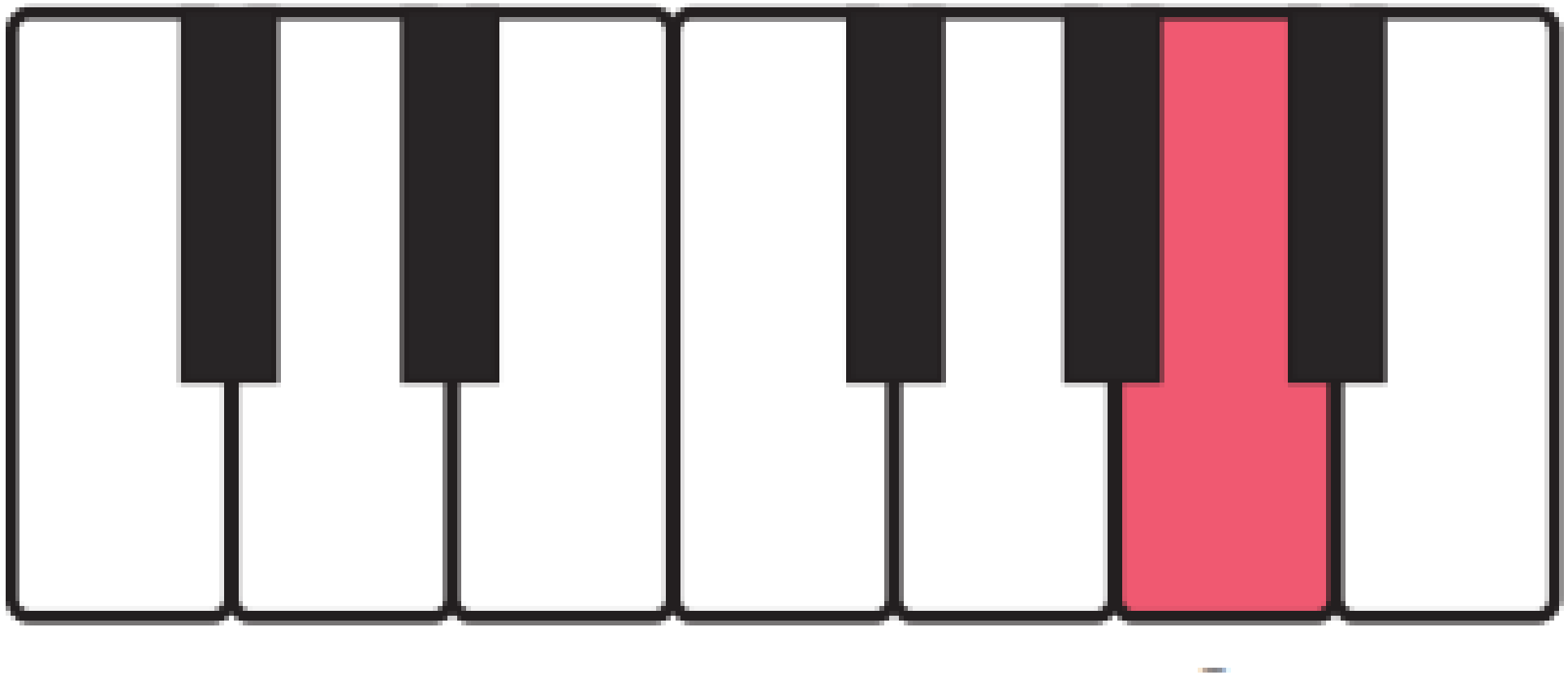

Which key is highlighted?

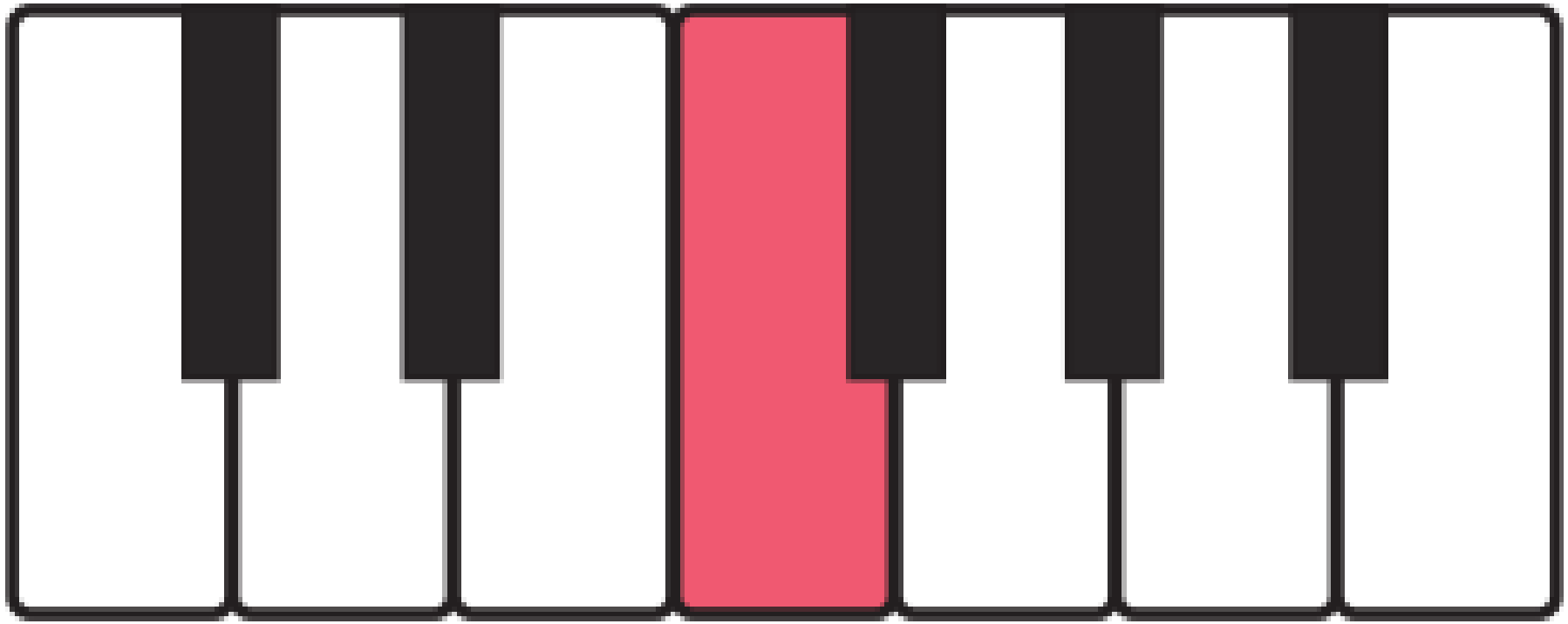

♯ = sharp ♭ = flat

Answers

1. F
2. C♯ or D♭
3. A
4. F♯ or G♭
5. B
6. A♯ or B♭
7. E
8. D♯ or E♭
9. C
10. G♯ or A♭
11. G
12. D
13. D♯ or E♭
14. B
15. C♯ or D♭
16. A♯ or B♭
17. A
18. F